First Grade Summer Mathematics Review #1

Name:

1-1 Look at the pattern.

Orde what comes next.

Use and to make the same pattern as above.

1-2 Orcle to show the number thirty:

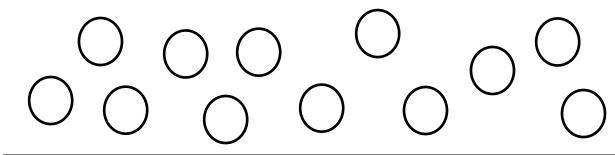
1-3 Orde the equation that is NOT true.

7=5+2 2+3=5+3

8=8+0 4+3=8 1

Name: ___

2-1 Stephanie is sharing her cookies equally with three friends: Karen, Evelyn and Whitney. All of the girls want to have the same amount of cookies, including Stephanie. Put a circle around the number of cookies that each of the girls will get.



2-2 Fill in the blanks to make the equations true.

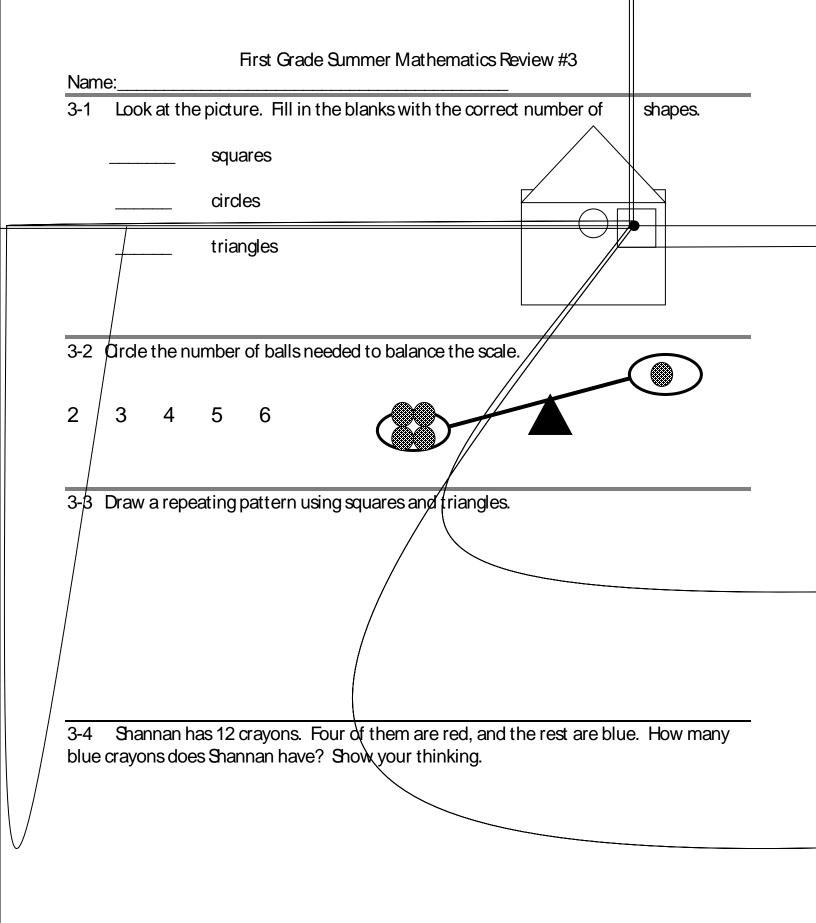
8=____+3 5+5=9+____

2-3 Lisa has 4 red stickers and 8 green stickers. How many stickers does she have in all? Show your thinking.

_____stickers

2-4 There are 5 cats and 2 dogs outside. How many animals are outside altogether? Write a number sentence below to solve.

_____= ____animals



First Grade Summer Mathematics Review #4

Name: Complete the following equations: 4-1 A. 3+5=____ B. _____--5=3 C. 5+3=____ D. _____-- 3 = 5 4-2 Complete the following problems. 6 dimes is the same as _____¢

- nickels is the same as 80¢. B.
- Ben read 8 pages in his book on Monday. 4-3 Ben had read 15 pages by Wednesday.

A.


How many pages did he read on Tuesday? Show your work.

Draw a growing pattern using rectangles and circles. 4-4

2022 Arlington Public Schools Grade 1 Summer Reviews

```
Name:___
```

6-1 Which picture does not belong? Orcle your answer.



6-2 Sue had 9 pencils. Alex gave her some more pencils. Now Sue has 14 pencils. How many pencils did Alex give her? Show your thinking.

_____pencils

6-3 Draw a rectangle, then draw a square. What is one way that they are the same? What is one way that they are different?

Name:

7-1 Darryl had some markers. Wanda gives him 5 more. Now Darryl has 14 pencils. How many pencils did Darryl have to start with? Show your thinking.

			pen	cils	
7-2	Count by tens.				
10), 20, 30,,				
7-3	Solve the following p	oblem. Show	w your wo	rk.	
	Jenny has 14				
	She eats 7				
	How many	are left?			
7-4				Tell the numb	per of:
	Draw a triangle.			sides	vertices
	Draw a rectangle.				vertices
				ng	

First Grade Summer Mathematics Review #10

First Grade Mathematics Summer Review Answer Key

6-1

- 1-1 Check student work 1-2 Check student work
- 1-3 2 + 3 = 5 + 3
- 1-4 1
- 2-1 3
- 2-2 8 = <u>5</u> + 3 5+5 = 9+<u>1</u>
- 4+4=0+8 9=5+4
- 2-3 12
- 2-4 5+2=7,7 animals
- 3-1 5 squares, 5 circles, 2 triangles 3-2 3 3-3 Check student work
- 3-4 8

- 6-2 6-3
- 9 pencils 7-1
- 40, 50, 60, 70, 80 7-2
- 7 cherries (14 7 = 7)7-3
- Triangle 33: The gave dest Tf)]T 0 000 q.89 227.93 360.01 360. 7-4 Rectangle 4 sides, 4 vertices, 4 right angles
- 4 cookies 8-1
- 8-2 2 more pencils 8-3

- 4-1 A. 8, B. 8, C. 8, D. 8
- 4-2 60 cents/ 16
- $7 \text{ pages}(15 \ 8=7)$ 4-3
- Check student work 4-4
- 5-1 Check student work
- 5-2 25 cents
- 5-3 A. 10, B. 7, C. 9